Name: _____ Date: _____

WHICH IS THE LONGEST?

Purpose: This activity promotes an understanding of relational language.

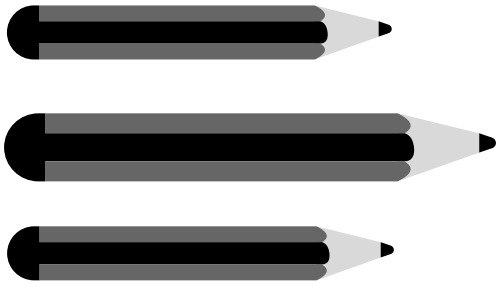

Directions: Which of the things below are the longest in each group? Write down the number of the longest item in each set in the box on the right.

1

2

3

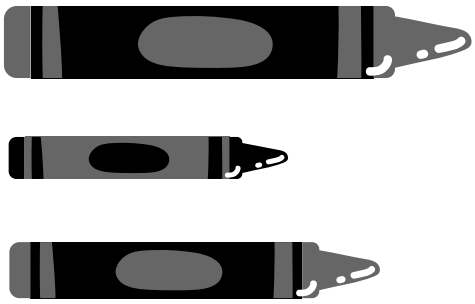

1

2

3

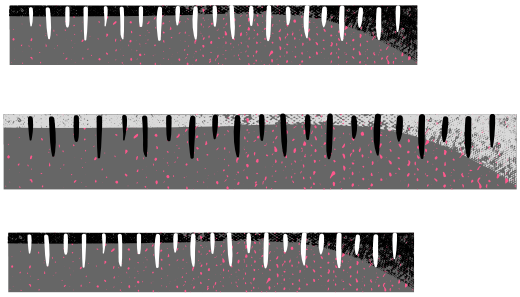

1

2

3